Part 1 (Section 3) **Regression and Correlation** **Statistics**

It is to explore and study of the **relationship** between **two variables** (x , y) with the objective of formulating an equation between the two variables and using that equation to predict one from the other.
(x is also called independent, explanatory, or predictor variable)
(y is also called dependent, response variable). So, a response variable is the variable whose value can be explained by the predictor variable. **Online calculator**

Steps

1. To find the **nature of the relationship** (Linear or non-linear, positive, or negative relationship or no relationship) by doing a scatter diagram, y versus x

2. To measure the **strength of this relationship** by computing the correlation coefficient $= r$

3. Finding **slope** and **y-intercept** for equation of the best fitted- line (**regression equation** = $y = ax + b$) between x , y variables.

4. Using the regression equation to **estimate or predict** one variable from the other.

Nature of relationship:
Positive: Both variables either increasing or decreasing $x \uparrow\uparrow y$ **or** $x \downarrow\downarrow y$
Negative: When one variable increases the other one decreases or vice versa. $x \uparrow\downarrow y$ **or** $x \downarrow\uparrow y$

What do you think is the nature of relationship between x and y variables? ***Answers at the bottom***

	x **Independent, Explanatory, or Predictor** variable	y **Dependent, or response** variable	Nature of relationship Positive, Negative
1	Hours of study per week for stat class	Stat test score	+ , − , *None*
2	Mortgage rate	Number of loans refinanced	+ , − , *None*
3	Average height of the parents	Height of the sons or daughters	+ , − , *None*
4	No. of absences in a semester for stat class	Stat test scores	+ , − , *None*
5	Daily temperature in summer	Water or electric consumption	+ , − , *None*
6	$ amount spent on advertisement	Monthly sales	+ , − , *None*
7	Fat consumption	Cholesterol level	+ , − , *None*
8	Number of years of education	Monthly salary	+ , − , *None*
9	Number of hours watching TV/week	GPA	+ , − , *None*
10	Ice cream sales	Number of drownings	+ , − , *None*

1) + **2)** − **3)** + **4)** − **5)** + **6)** + **7)** + **8)** + **9)none** **10) none (Lurking variable)**

Steps to do a Correlation and Regression problem

1. Constructing a Scatter diagram and comment on its nature (linear or non-linear, positive or negative, strong or weak relationship). **Online calculator**

Why do we need a scatter diagram?

a) To see if data exhibit a **linear pattern** or not
b) To see if linear pattern is **positive or negative**
c) To see how closely (**strongly or perfectly**) data are **clustered around** the **a straight line.**
d) To detect any **outlier** (a point that is lying far away from the other data points).

Different Possible shapes of a Scatter Diagram

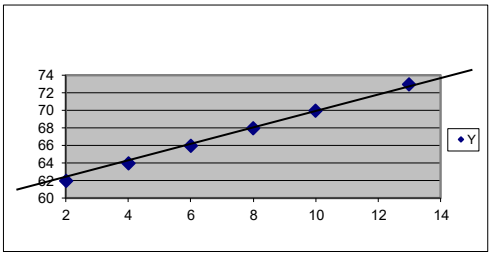

$r = 1$
Perfect Positive Linear Correlation

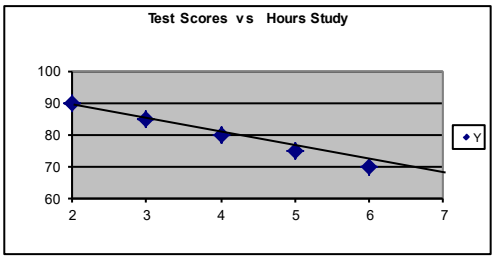

$r = -1$
Perfect Negative Linear Correlation

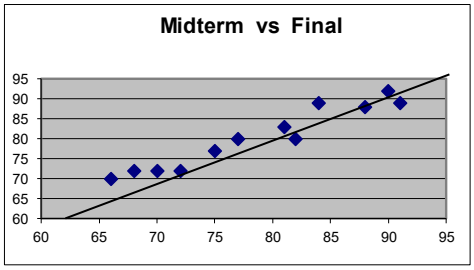

Strong Positive Linear Correlation

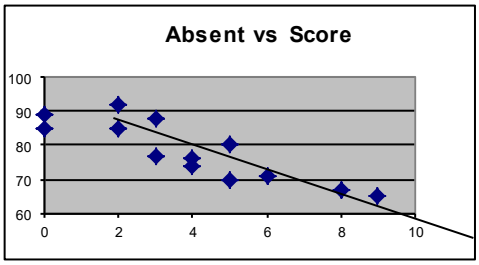

Strong Negative Linear Correlation

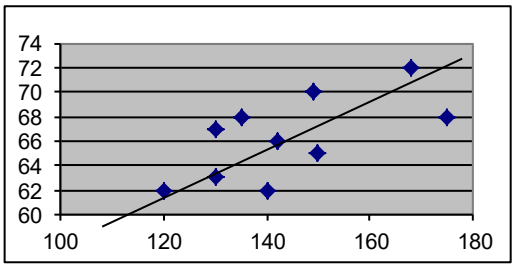

Positive Linear Correlation

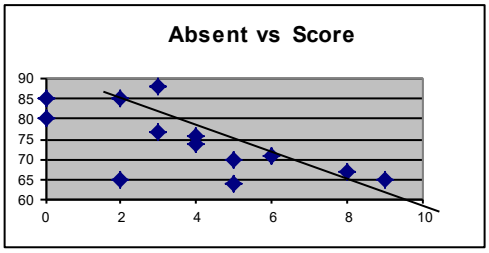

Negative Linear Correlation

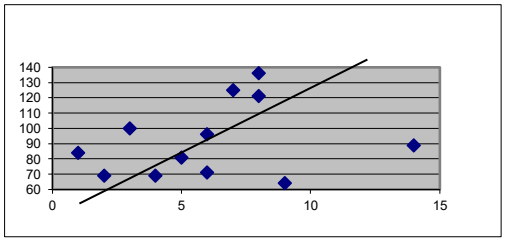

No Correlation

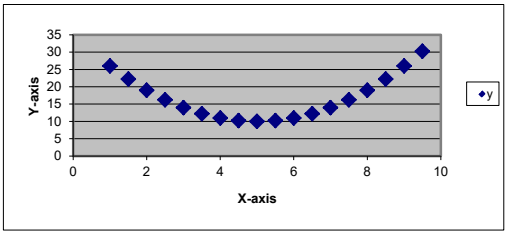

Non linear relationship

Very important: If pattern of data is not linear (looks like a **curve**) or it has an **outlier,** or it show **no pattern** then **linear regression method** is **not valid** and **not applicable.**

2 Computing $r =$ Correlation Coefficient (**the measurement of strength of relationship between 2 variables)** by formula given by $r = \dfrac{n\sum xy - \sum x \sum y}{\sqrt{n\sum x^2 - (\sum x)^2}\sqrt{n\sum y^2 - (\sum y)^2}} =$ or using Ti calculator and comment on its strength. The value of r is always between $-1 \le r \le 1$ **Online calculator**

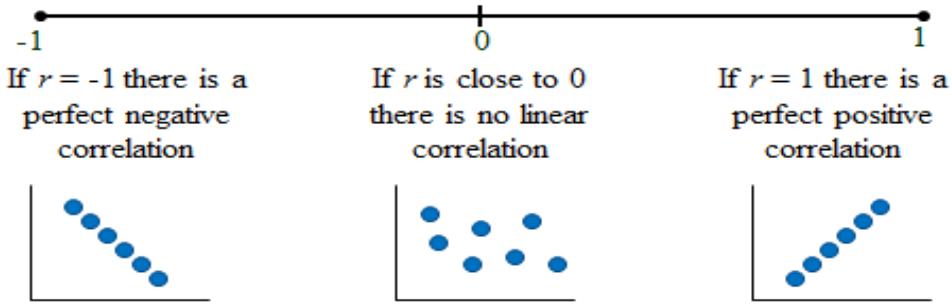

Linear Correlation Coefficient and scatter Diagram

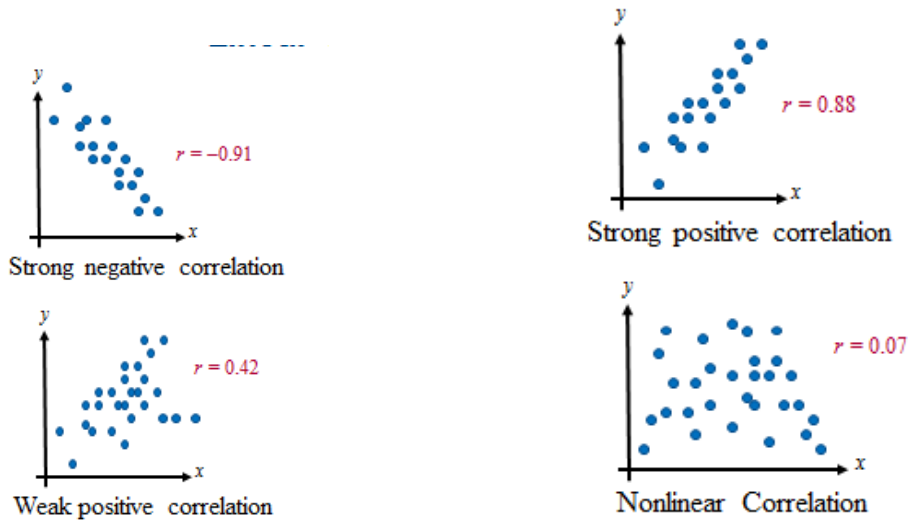

3. Computing $\overline{x}, \overline{y}, s_x, s_y$,

4. Using the **formula or TI calculator** to computing Slope (a) and y-intercepts (b) for the regression equation $y = ax + b$ by formula $Slope = a = \dfrac{n(\sum xy) - (\sum x)(\sum y)}{n(\sum x^2) - (\sum x)^2}$ and $y\text{-}itc = b = \dfrac{(\sum y)(\sum x^2) - (\sum x)(\sum xy)}{n(\sum x^2) - (\sum x)^2}$

5. Using a , b and inputting them into regression equation $y = ax + b$, then use this equation to **estimate or predict** one variable from the other. Estimated values are labeled as y' (y -prime) and x' (x -prime).

Guideline for using the regression line:

1. If there is no significant linear correlation, do not use the regression equation.

2. When using the regression equation for prediction, **stay** within the range of the available sample data.

3. A Regression equation based on old data is not necessarily valid now.

Marginal Change (Slope): in a variable is the amount that it changes in y-variable when the x-variable increases by one unit.
Outlier: is a point that is lying far away from the other data points.

Is there a relationship between hours of study and test scores? Online calculator

	x = Hours Study/week	y = Test Score	x^2	y^2	$x\,y$
1	5	72	25	5184	360
2	10	88	100	7764	880
3	13	92	169	8464	1196
4	8	80	64	6400	640
	$\Sigma x = \mathbf{36}$	$\Sigma y = \mathbf{332}$	$\Sigma x^2 = \mathbf{358}$	$\Sigma y^2 = \mathbf{27792}$	$\Sigma xy = \mathbf{3076}$

1.

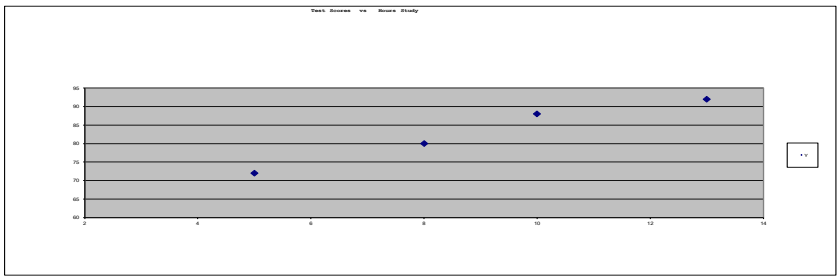

Use the data and plot the data as a scatter diagram and **comment** on the pattern of the points.

Strong Positive

Linear Correlation

2. Compute the correlation coefficient and **comment** on that: ***a very strong positive linear correlation.***

$$r = \frac{n\sum xy - \sum x \sum y}{\sqrt{n\sum x^2 - (\sum x)^2}\sqrt{n\sum y^2 - (\sum y)^2}} = \frac{(4)(3076) - (36)(332)}{\sqrt{4(358) - (36)^2}\sqrt{4(27792) - (332)^2}} = \frac{12304 - 11952}{\sqrt{136}\sqrt{944}} = \frac{352}{358.307} = 0.9824$$

3. Compute the slope and y-intercept and write the equation of regression line.

$$\textbf{\textit{Slope}} = \boldsymbol{a} = \frac{n\left(\sum xy\right) - \left(\sum x\right)\left(\sum y\right)}{n\left(\sum x^2\right) - \left(\sum x\right)^2} = \frac{4(3076) - (36)(332)}{4(358) - (36)^2} = \frac{12304 - 11952}{1432 - 1296} = \frac{352}{136} = \mathbf{2.588 = 2.59}$$

$$\textbf{\textit{y - itc}} = \boldsymbol{b} = \frac{\left(\sum y\right)\left(\sum x^2\right) - \left(\sum x\right)\left(\sum xy\right)}{n\left(\sum x^2\right) - \left(\sum x\right)^2} = \frac{(332)(358) - (36)(3076)}{4(358) - (36)^2} = \frac{118856 - 110736}{1432 - 1296} = \frac{8120}{136} = \mathbf{59.71}$$

$$\boldsymbol{y = a\,x + b = 2.59\,x + 59.71}$$

4. Explain the slope based on the regression equation and the in relation of x and y variables.

   In general for every additional hour of study per week the score goes up by 2.59 points.

5. Compute average and standard deviation for both x and y variables.

$$\bar{x} = 36/4 = \mathbf{9}\ \ hrs \quad s_x = 3.37 \qquad \bar{y} = 332/4 = \mathbf{83} \quad s_y = 8.87$$

6. If one student studies 10 hours a week, use **Reg. Equ.** to estimate her test score. $x = 10\ hrs,\ \ y' = 85.61$

$x = 10\ hrs,\ \ y' = 85.61$

7. If one student has test score of 90, use **Reg. Equ.** to estimate number of hours he spends studying per week.

   and if $y = 90,\ \ x' = 11.69$ hrs

TI-83/84

Input x-values in L1and y-values in L2

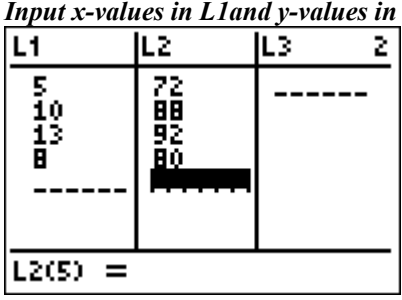

2nd STAT PlOTS

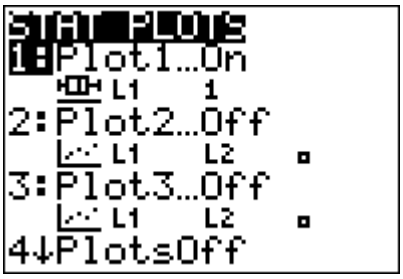

for type, ***select the first option***

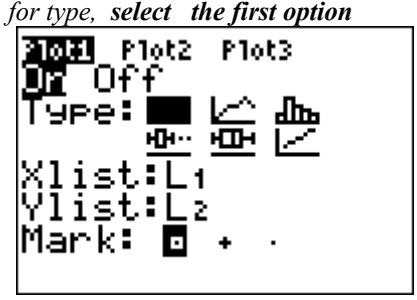

Zoom 9

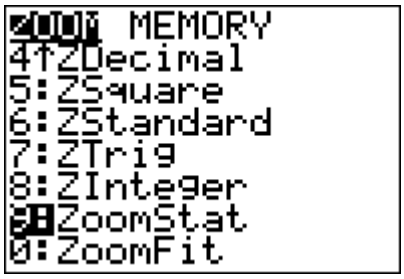

Result: Scattered Plot

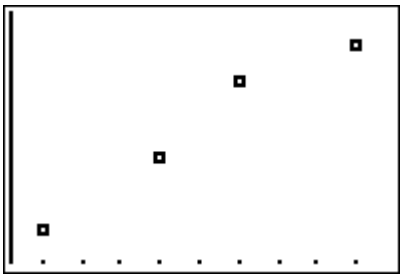

2n d →0

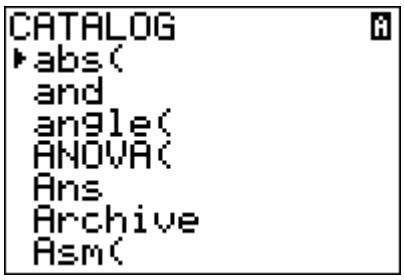

select Diagnostic on →enter

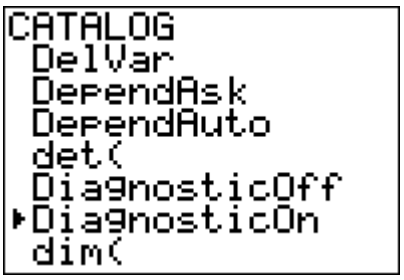

enter

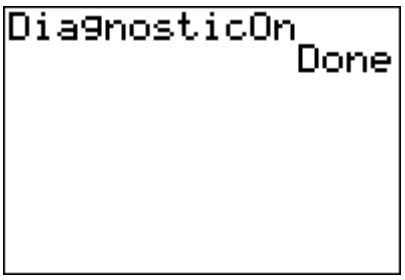

stat → calc → Option 4

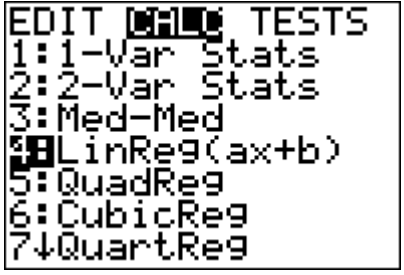

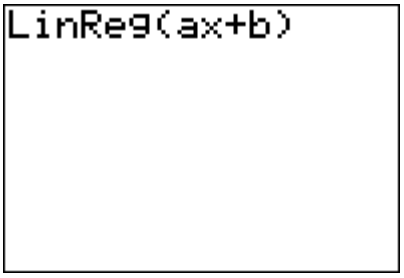

enter → L1 , L2

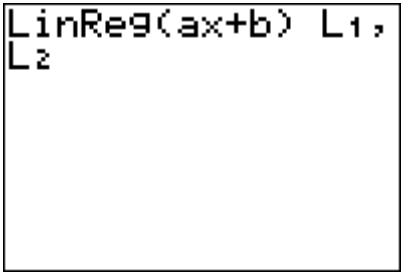

Results

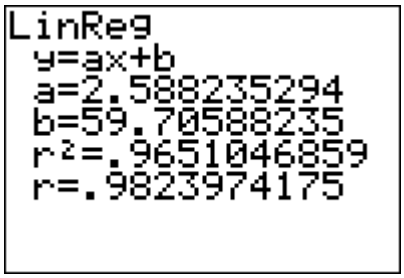

More Practice

Online calculator

	x = Hours Study/week	y = Test Score	x^2	y^2	$x\,y$
1	5	72			
2	10	88			
3	13	92			
4	8	80			
5	6	77			
6	4	64			
	$\sum x = 46$	$\sum y = 473$	$\sum x^2 = 410$	$\sum y^2 = 37817$	$\sum x\,y = 3794$

1.

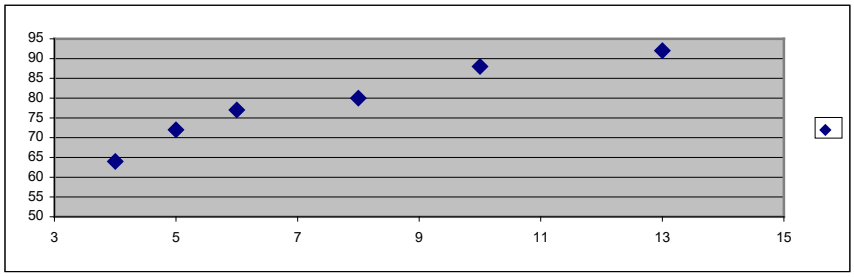

Use the data and plot the data as a scatter diagram and **comment** on the pattern of the points.

Comment: A very strong positive linear correlation.

2. Compute the correlation coefficient and **comment** on that $r = 0.963$ Very strong…?

3. Compute the slope and y-intercept and write the equation of regression line. Slope = a = 2.92, y-itc = b = 56.41

$$y = a\,x + b = 2.92\,x + 56.41$$

4. Explain the slope based on the regression equation and the in relation of x and y variables.
   In general for every additional hour of study per week the score goes up by 2.92 points.

5. Compute average and standard deviation for both x and y variables. $\bar{x} = 7.67$, $\bar{y} = 78.83$, $s_x = 3.386$, $s_y = 10.28$

6. If one student studies 6 hours a week, use **Reg. Equ.** to estimate her test score. $x = 6$, $y' = 73.93$

7. If one student has test score of 85, use **Reg. Equ.** to estimate number of hours he spends studying per week. $y = 85$, $x' = 9.79$

Regression and correlation

Questions:

a) Can Correlation coefficient be more than 1?
b) Can Correlation coefficient be less than 1?
c) Can correlation coefficient be close to zero? If yes what does that mean?
d) If the slope of the regression line is negative, then what it suggests about the nature of relationship between two variables?
e) In regression and correlation, what are the different names that we can label x and y variables?

A.

	x = Hours Study/week	y = Test Score	x^2	y^2	$x\,y$
1	7	68			
2	11	86			
3	16	98			
4	12	88			
5	8	79			
6	6	69			
	$\sum x = 60$	$\sum y = 488$	$\sum x^2 = 670$	$\sum y^2 = 40370$	$\sum x\,y = 5092$

1. Use the data and plot the data as a scattered diagram and **comment** on the pattern of the points.

2. Compute the correlation coefficient and **comment** on its value _____

3. Compute the slope and y-intercept and write the equation of regression line.

4. Explain the slope based on the regression equation and the in relation of x and y variables.

5. Compute average and standard deviation for both x and y variables.

6. If one student studies 10 hours a week, use **Reg. Equ.** to estimate her test score.
7. If one student has test score of 90, use **Reg. Equ.** to estimate number of hours he spends studying per week.

B

X = Experience(yrs)	14	3	5	6	4	9	18	5	16
Y = Monthly Salary $(000)	42	24	33	31	29	39	47	30	43

1. Use the data and plot the data as a scattered diagram and **comment** on the pattern of the points.

2. Compute the correlation coefficient and **comment** on its value_____

3. Compute the slope and y-intercept and write the equation of regression line._____

4. Explain the slope based on the regression equation and the in relation of x and y variables.

5. Compute average and standard deviation for both x and y variables._____

6. If some one's experience is 10 years old, use **Reg. Equ.** to estimate his salary. _____

7. If some one's salary is $38, 000, use **Reg. Equ.** to estimate her experience. _____

C.

X= Midterm	75	68	82	91	84	77	72	88	90	66	70	81	59
Y= Final	77	72	80	89	89	80	72	88	92	70	72	83	66

1. Use the data and plot the data as a scattered diagram and **comment** on the pattern of the points.

2. Compute the correlation coefficient and **comment** on its value_____

3. Compute the slope and y-intercept and write the equation of regression line._____

4. Explain the slope based on the regression equation and the in relation of x and y variables.

5. Compute average and standard deviation for both x and y variables._____

6. If some one gets 74 on the midterm estimate his final score._____

7. If some one gets 74 on the final estimate her midterm score._____

_____

D.

X = Number of times absent	2	3	5	2	6	0	4	3	9	5	0	4	8
Y = Average test scores	92	88	80	85	71	85	74	77	65	70	89	76	67

1. Use the data and plot the data as a scattered diagram and **comment** on the pattern of the points.

2. Compute the correlation coefficient and **comment** on its value_____

3. Compute the slope and y-intercept and write the equation of regression line._____

4. Explain the slope based on the regression equation and the in relation of x and y variables.

5. Compute average and standard deviation for both x and y variables._____

6. If some one has been absent 7 times, then estimate his average test score._____

7. If some one's average test score is 90, then estimate the number of absentees she might have_____

Answers

Problem A

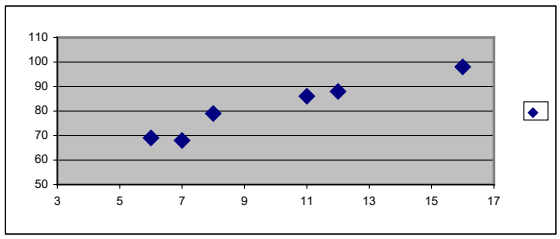

	x	y
Mean	10	81.33
St Dev.	3.74	11.66
Correl Coeff	$r =$ 0.972	
Slope	3.03	
Y-itc	51.05	

Y = 3.03 X + 51.05
X = 10 , y' = ? = 81.35
Y = 90 , x' = ? = 9.79

Problem B

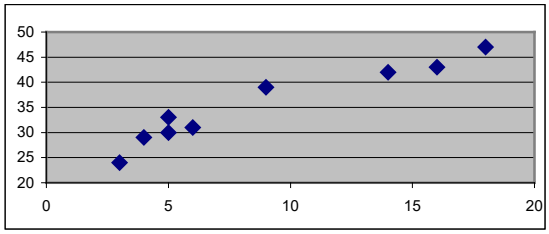

	x	y
Mean	8.889	35.333
St Dev.	5.667	7.697
Correl Coeff	$r =$ 0.961	
Slope	1.305	
Y-itc	23.730	

Y = 1.305 X + 23.73
X = 10 , y' = ? = 36.78
Y = 38 , x' = ? = 10.93

Problem C

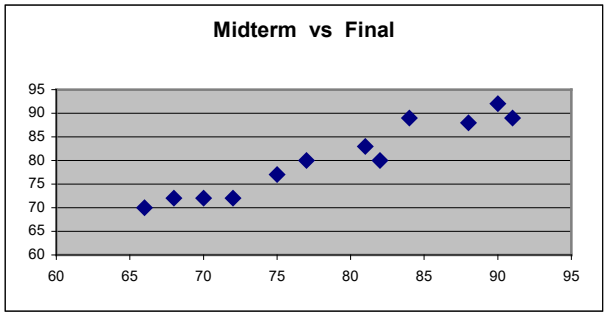

Mean	77.154	79.231
St Dev.	9.915	8.506
Correl Coeff	$r =$ 0.971	
Slope	0.833	
Y-itc	14.971	

Y = 0.833 X +14.971
X = 74 , y' = ? = 76.61
Y = 74 , x' = ? = 70.86

Problem D

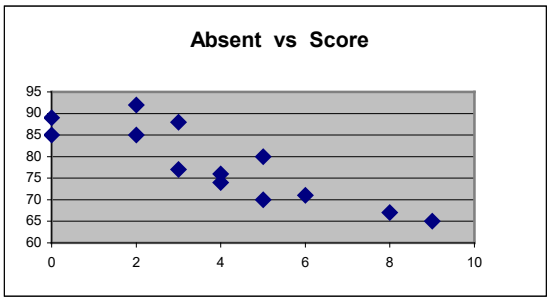

Mean	3.923	78.385
St Dev.	2.722	8.856
Correl Coeff	$r =$ −0.870	
Slope	−2.830	
Y-itc	89.485	

Y = −2.83 X + 89.485
X = 7 , y' = ? = 69.68
Y = 90 , x' = ? = −0.18